TSLPRB POLICE CONSTABLE PRELIMINARY 2016
TRANSPORT & EXPORT CONSTABLES
MEMORY BASED PAPER

1. The Paris Climate Agreement is an agreement within the framework of the

1. UNFCOP 2. UNFCCC

3. UNEP 4. UNFENV

2. The Commission constituted by the Central Government to inquire into Nirbhaya incident and suggest measures for women safety is

1. Justice Usha Mehra Commission

2. Justice Verma Commission

3. Justice Leelaseth Commission

4. Justice Indira Jai Singh Commission

3. Which one of the following districts of Telangana experienced the lowest population growth rate during 2001-11?

1. Mahabubnagar 2. Medak

3. Hyderabad 4. Adilabad

4. In IRNSS, the total number of Satellites in orbit

1. Seven 2. Eight

3. Five 4. Six

5. Which one of the following Article in the Indian Constitution related to the concept of social Jestice?

1. Article 39 2. Article 40

3. Article 37 4. Article 38

6. The Consumer Rights Protection Act in India was enacted in

1. 1984 2. 1983

3. 1986 4. 1985

7. who is the Author of recently released book "The Unseen Indira Gandhi'?

1. Aravind Adiga 2. Salman Rushdie

3. K.P.Mathur 4. Arunima Sinha

8. Telangana Government's Double Bod Room Scheme, each house will be built with an extent of

1.550 Sq.ft 3. 500 Sq.ft

2. 560 Sq.ft 4. 525 Sq.ft

9. Which Panchayat from Telangana was selected as pilot Panchayat under the E-Panchayat programme of the Central Government?

1. Choutuppal 2. Hazurnagar

3. Pragatinagar 4. Jammikunta

10. The Focal theme of the 103th Indian Science Congress in Mysore?

1. Science, Population and Development

2. Science India: Professionalism, Accountability

3. Science & Technology for Indigenous Development

4. Science in Society

FRESHERS NOW

TSLPRB POLICE CONSTABLE PRELIMINARY 2016
TRANSPORT & EXPORT CONSTABLES
MEMORY BASED PAPER

11. The pH value of normal Human blood is approximately

1. 12.6 2.6.2

3.3 4.7.4

12 An Indian academician appointed as a member of United Nations University Council?

1. Shanta Sinha 2. Vidyalatha

3. Radha Kumar 4. Arundhati Roy

13. India's first online portal on cultutal heritage launched recently:

1. Sahapaedia 3. Konark

2. Ashoka 4. Uday

14. 'Blue Economy' means

1. Marine based economic development

2. Profit from Dolphin production

3. The sky based economic development

4. Profit from fish production

15. India's food grain production in the year 2015- 16 is about

1. 240.6 Million tons 2. 201.06 Million tons

3. 253.2 Million tons 4. 223.3 Million tons

16. Montreal Protocol is related to

1. Access and Benefit sharing

2. Detect climate changes

3. Protection of Ozone layer

4. Conservation of Bio-diversity

17. The 'Great Indian Bastard' is the State bird of

1. Rajasthan 2. Karnataka

3. Andhra pradesh 4. Gajarat

18. The present Lok Sabha at centre is

1. Sixteenth 2. Seventeenth

3. Fourteenth 4. Fifteenth

19. 'Pochera' waterfall is located in the district of

1. Adilabad 3. Khammam

2. Karimnagar 4. Warangal

20. Who is the Chairman appointed by the Planning Commission to restructuring centrally sponsored schemes?

1. Dr. C.Ranga Rajan 2. S.P.Gupta

3. B.K.Chaturvedi 4. Raghuram Rajan

21. Which Supreme Court case pronounced that Preamble is a part of basic structure of Indian Constitution?

1. Minerva Mills

2. S.R.Bommai

3. Golaknath

4. Keshavananda Bharati

FRESHERS NOW

TSLPRB POLICE CONSTABLE PRELIMINARY 2016
TRANSPORT & EXPORT CONSTABLES
MEMORY BASED PAPER

22. The Indian Railways launched a train package to cover important Tourist centres in the country is named as

1. Mere Buzur-Mere Teerth

2. Punya Teerth

3. Bharat Darshan

4. Theerth Darshan

23. Match the following pairs correctly related to 'Aasara' scheme

I. Old age people	A. Pink Card
II. Widows	B. Blue Card
III. Physically Challenged	C. Green Card

1. I-C, II-A, III-B

2. I-B, II-A, III-C

3. I-B, II-C, III-A

4. I-A, II-B, III-C

24. The Five rupee Meal Scheme 'Saddimuta' introduced by the Telangana Government to cater

1. Labour 2. Employees

3. Students 4. Farmers

25. The country which will host the 8th BRICS conference in 2016

1. India 2. China

3. Brazil 4. South Africa

26. Which International Environment Conference passed the Agenda 21 Action Plan?

1. Kyoto Protocol 3. Montreal

2. Nagoya Protocol 4. Earth Summit

27. What is meant by ANUBHAV?

1. Anti-Tank Missile

2. Application related to the safety of women

3. The online platform (software) started by the Department of Pension & Pensioners.

4. The newly introduced coast guard ship

28. Who was the women from Uttarakhand approached Supreme Court over "Talak"?

1. Razia Sultana 2. Shayaro Banu

3. Shigerubanu 4. Asif Siddiqui

29. Who is the present Director General of International Crop Research Institute Semi-Arid Tropies?

1. N. Ayyappan 2. David Bergvinson

3. William War 4 Juris Stock

30. Who among the following became the Prime Minister of India as a member of Rajya Sabha

A. Indira Gandhi B. V.P.Singh

C. Deve Gowda D. Manmohan Singh

1. C and D 2. only D

FRESHERS NOW

3. A, C and D 4. B, C and D

31. Acid rain is mainly caused by

1. Carbon dioxide

2. High Humidity in the air

3. Sulphur dioxide

4. Mercury

32. Which one of the following region does NO fall under Bio-diversity Hotspot?

1. Deccan Plateau 3. Himalayas

2. Sundaland 4. Western Ghats

33. Match the following with a suitable answer.

Related issue
A Estimation of Poverty Line
B. NBFC Reforms
C. Capital Account Convertibility
D. Banking Reforms

Committee
I. Tarapore Committee
II. Shah Committee
III. Tendulkar Committee
IV. Narasimham Committee

1. A-II, B-III, C-I, D-IV

2. A-IV, B-I, C-II, D-III

3. A-III, B-II, C-I, D-IV

4. A-III, B-I, C-II, D-IV

34. The Mobile App launched by the Telangana RTA on 30th March, 2016.

1. Road Vallet 3. M-Vallet

2. E-Road 4. E-Vallet

35. Which of the following diseases are caused by Virus?

A. Zika B. Meningitis C. Dengue

1. A and C 2. A, B and C

3. A and B 4. B and C

36. Who is the winner of Asian Kabaddi Champion-2016?

1. Pakistan 2. Sri Lanka

3. India 4. Bangladesh

37. Read the following Statements and choose the correct answer:

A. Wheeler Island is named after Abdul Kalam

B. Wheeler Island is located close to Kerala Coast in the Arabian Sea.

1. A and B 2. Neither A nor B

3. A only 4. B only

38. The Chairman who submitted the Report on (Reservation for Jats) in Haryana State is the role of officials during Jat agitation

1. Rajendramal Lodha

2. Justice Narsimha Reddy

3. Prakash Singh

FRESHERS NOW

TSLPRB POLICE CONSTABLE PRELIMINARY 2016
TRANSPORT & EXPORT CONSTABLES
MEMORY BASED PAPER

4. Mukul Mudgal

39.India's Rank in 2015 Human Development Index

1.140 2. 136

3. 131 4. 130

40. The Man Booker International Prize-2016 was awarded to

1. Han Kang & Alice Munroe

2. Lidia Davis

3. Alice Munroe

4. Phillip Roath

41. The Indian American women who appointed as US Ambassador to Chad in Africa?

1. Tulasi Gabbard 2. Geeta Pasi

3. Rama Rajeswari 4. Atitha Srinivasan

42. Which of the following city ranked first (most polluted) as per the recently published WHO Survey for 2016?

1. Gwalior 2. Beijing

3. New Delhi 4. Zabol

43. Match the following correctly:

A. Japan I. DAX

B. Australia II. Nikket

C. U.S.A III. NASDAQ

D. Germany IV. All Ordinaries

1. A-II, B-IV, C-III, D-I

2. A-II, B-I, C-IV, D-III

3. A-II, B-I, C-III, D-IV

4. A-I, B-IV, C-III, D-II

44. The Pacific Tsunami Warning Centre is located at

1. Peru 2. Singapore

3. Ukraine 4. Hawaii

45. Olive Ridley tortoises are NOT found in the area of

1. Rushi Khulya 2. Nanda Devi

3. Gahir Mata 4. Devi

46. Which among the following years recorded the least average inflation rate in India?

1. 2014-15 2. 2015-16

3. 2012-13 4. 2013-14

47. Which Chemical is sprayed on clouds to produce artificial rainfall?

1. Silver Iodide 2. Ferrous Sulphate

3. Potassium Bromide 4. Silver Nitrate

48. The Vitamin predominantly found in the ripe Mangoes is

1. Vitamin-C 3. Vitamin-A

2. Vitamin-D 4. Vitamin-B

FRESHERS NOW

TSLPRB POLICE CONSTABLE PRELIMINARY 2016
TRANSPORT & EXPORT CONSTABLES
MEMORY BASED PAPER

49. Which of the following is NOT a tributary of Krishna river?

1. Ghataprabha 3. Bhima

2. Purna 4. Malaprabha

50. Right to Property is not a Fundamental Right according to the Constitutional Amendment of

1. 43rd Constitutional Amendment

2. 44th Constitutional Amendment

3. 40th Constitutional Amendment

4. 42nd Constitution Amendment

51. How many States in India have Legislative Council at present?

1. Seven 2. Eight 3. Five 4. Six

52. The 14th Finance Commission's recommendations are applicable for the period of

1. 2020-25 2. 2010-15

3. 2012-17 4. 2015-20

53. The distict with lowest Per Capita Income in Telangana State at present.

1. Nizamabad 2. Medak

3. Mahabubnagar 4. Adilabad

54. Which of the following Committee's constituted to inquire into Centre-State relationship in India?

A. Rajamannar Committee.

B. Sarkaria Commission

C. Poonchi Commission

1. A, B and C 3. B only

2. C and A 4. A and B

55. Who was the Governor General of India when Sati system was abolished?

1. Dalhousie 2. Wellington

3. William Bentinck 4. Lord Canning

56. The tenure of Chairperson of National Commission for Women, India is

1.4 Years 2. 5 years

3. 2 years 4.3 Years

57. The guidelines laid down by the Supreme Court of India for dealing with sexual harassment of women at work place in the case of

1. Menaka Gandhi 2. Nirbhaya

3. Mohini Jain 4. Vishakha

58. Which Indian Film has won the Best Film at the Asian New Talent Awards in the 19th Shanghai International Film Festival?

1. Kapoor & Sons

2. Buddha in a Traffic Jam

3. Thithi

4. Airlift

FRESHERS NOW

TSLPRB POLICE CONSTABLE PRELIMINARY 2016
TRANSPORT & EXPORT CONSTABLES
MEMORY BASED PAPER

59. Who wrote the book "India wins Freedom"?

1. Swami Vivekananda

2. S.N.Mukherjee

3. Maulana Abul Kalam Azad

4. Ravindranath Tagore

60. In which city the Theosophical Society was founded?

1. San Francisco 3. New York

2. Kolkata 4. Toronto

61. On 23rd March, 1931, in which Jail Rajguru. Sukhdev, Bhagar Singh ware hanged by the British Government?

1. Yarawada-Pune 2. Andaman

3. Allahabad 4. Lahore

62. What is the famous Dance of the Kakatiya period?

1. Perini Shivatandayam

2. Kakati Keli

3. Chindu

4. Yakshaganam

63. The Warangal Inscription issued in Telangana Dialect during the 9th century was known as

1. Anumakonda Inscription

2. Pillalamarri Inscription

3 Gudur Inscription

4. Korivi Inscription

64. The Telangana talli holds Batukamma in one hand, what is in the other hand?

1. Ear of Corn (Maize)

2. Indian Roller/Blue Jay

3. Bonam

4. Rose Flower

65. What is the name of the Telangana mahasabha Conference hold on 11th August, 1997 at Suryapeta?

1. Dhokathinna Telangana

2. Bangaru Telangana

3. Tiragabadda Telangana

4. Dagaabadda Telangana

66. 'Ujjaini Mahankaali' Temple in Secunderabad was built by

1. Raja Bahadoor Venkatrama Reddy

2. Krishna Swamy Mudaliyar

3. Padma Rao Mudaliyar

4. Suriti Appaiah

67. Which is the famous Buddhist site in Nalgonda district that was recognised in 1960 as the Protected Archeological Monument?

1. Nelakondapally 2. Tirumalagiri
3. Kolanupaka 4. Phanigiri

FRESHERS NOW

TSLPRB POLICE CONSTABLE PRELIMINARY 2016
TRANSPORT & EXPORT CONSTABLES
MEMORY BASED PAPER

68. Which prison is called as the 'Andaman of Nizam State"?

1. Karimnagar 2. Chanchalgada

3. Mannanuru 4. Warangal

69. On which day the 'Sadak Bandh' programme during Telangana agitation was organised?

1. 2013, March 12 2. 2013, March 24

3. 2013, March 11 4. 2013, March 21

70. Who first discovered the Nagarjunakonda fossils?

1. Alexander Ray 2. Cunningham

3. A.R. Saraswati 4. Colonel Mecanzie

71. In Telangana, during which Festival generally the flour recipe known as 'Malida Muddalu' is made

1. Dasara 2. Shivaratri

3. Bonaalu 4. Batukamma

72. Who is the present Chairman of the National Commission for Scheduled Tribes?

1. Suraj Bhanu 2. Kuldip Singh

3. Rameshwar Oraon 4. Punnaiah

73. To encourage Transparency and Accountability, when did the Parliament approved the Right to Information Act?

1. 2006 2. 2007

3. 2004 4. 2005

74.Who among the follow in was the first prominent Telangana Revolutionary fought against Tyranny of the Muslim Rulers the Telangana?

1. Sarval Papanna 2. Sarvanna

3. Hasan 4. Imam

75. What is the meaning of the word Kakati of the Kakatiya Dynasty?

1. Tree 2. Nandi

3. Pumpkin or Kushmandam 4. Boar

Directions: In the Question Nos. (76-80) given below there is a statement followed by two assumptions As 'A' and 'B'. An assumption is something supposed or taken for granted. You have to consider the statement and given assumptions and decide which of the assumption(s) is are implicit in the statement and choose the appropriate option from the given 4 options.

76. STATEMENT: TSRTC is proposing to increase the charges to meet the deficit.

ASSUMPTIONS:
A: Present RTC charges are low

B: If the charges are not increased the deficit cannot be met.

1. Both assumption A and B are implicit

2. Neither assumption A nor B are implicit

3. Assumption A only is implicit

4. Assumption B only is implicit

FRESHERS NOW

77. STATEMENT : Computer Education should be imparted from primary school level.

ASSUMPTIONS:

A: Learning computer skills is easier at this level.

B: Knowledge in computers has become necessary in this digital age.

1. Both assumption A and B are implicit

2. Neither assumption A nor B are implicit

3. Assumption A only is implicit

4. Assumption B only is implicit

78. STATEMENT: If you have any problems, bring them to me.

ASSUMPTIONS:
A : I can solve any problem.
B: You have some problems.

1. Both assumption A and B are implicit

2. Neither assumption A nor B are implicit

3. Assumption A only is implicit

4. Assumption B only is implicit

79. STATEMENT : Books are like friends which bring rich and lasting rewards.

ASSUMPTIONS:
A: You should choose your friends.
B: Books give us satisfaction.

1. Both assumption A and B are implicit

2. Neither assumption A nor B are implicit

3. Assumption A only is implicit

4. Assumption B only is implicit

80. STATEMENT : Consult me before making any decision.

ASSUMPTIONS:
A: You may take a wrong decision, if you don't consult me.

B: It is important to take right decision.

1. Both assumption A and B are implicit

2. Neither assumption A nor B are implicit

3. Assumption A only is implicit

4. Assumption B only is implicit

Directions (Q.Nos.81-85): This questions contains a statement followed by two arguments A and B. You are requiered to observe and choose correct option from the given four options:

81. STATEMENT: Should the sand quarrying be stopped.

ASSUMPTIONS:

A: Yes, it should be discouraged to protect the environment.

B: No, the construction activity cannot be stopped.

1. Both assumption A and B are valid

2. Neither assumption A nor B are valid

3. Assumption A only is valid

4. Assumption B only is valid

FRESHERS NOW

82. STATEMENT : Should distance education be dis couraged in India?

ASSUMPTIONS:

A: Yes, more universities are offering regular courses.

B: No, distance education is more useful in India.

1. Both assumption A and B are valid

2. Neither assumption A nor B are valid

3. Assumption A only is valid

4. Assumption B only is valid

83. STATEMENT : Should small scale industries be promoted in rural Telangana?

ASSUMPTIONS:

A: Yes, Rural People are creative.

B: Yes, this will help to reduce. unemployment problem at some extent.

1. Both assumption A and B are valid

2. Neither assumption A nor B are valid

3. Assumption A only is valid

4. Assumption B only is valid

84. STATEMENT : Should outer ring road at Hyderabad be closed since more fatal accidents are taking place?

ASSUMPTIONS:

A: Yes, it should be closed for public safety.

B: No, adequate safety measures to be enforced.

1. Both assumption A and B are valid

2. Neither assumption A nor B are valid

3. Assumption A only is valid

4. Assumption B only is valid

85. STATEMENT: Should Constables accept bribe, sometimes?

ASSUMPTIONS:

A: Yes, their salaries are low

B: No, they should always work honestly

1. Both assumption A and B are valid

2. Neither assumption A nor B are valid

3. Assumption A only is valid

4. Assumption B only is valid

Direction (Q. Nos. 86-90): In this questions there is a statement followed by two conclusions A and B. You have to take the given statements to be true even if they seem to be at variance with commonly known facts. Read all the conclusions and then decide which of the given conclusion(s) logically follow from the statement given in the question.

86.STATEMENT: All birds are monkeys. All monkeys are lions.

CONCLUSIONS:

A: All birds are lions.
B: All lions are monkeys.

FRESHERS NOW

TSLPRB POLICE CONSTABLE PRELIMINARY 2016
TRANSPORT & EXPORT CONSTABLES
MEMORY BASED PAPER

1. Both conclusions A and B follow the statement

2. Neither conclusion A nor B follows the statement..

3. Conclusion A only follows the statement

4. Conclusion B only follows the statement

87. STATEMENT:
Some tigers are snakes.
Some snakes are fish.

CONCLUSIONS:
A: Some chairs are fish.
B: All snakes are fish.

1. Both conclusions A and B follow the statement

2. Neither conclusion A nor B follows the statement

3. Conclusion A only follows the statement

4. Conclusion B only follows the statement

88. STATEMENT:
Some desks are bats.
No bat is black.

CONCLUSIONS:
A: Some bats are desks.
B: No desk is black.

1. Both conclusions A and B follow the statement

2. Neither conclusion A nor B follows the statement

3. Conclusion A only follows the statement

4. Conclusion B only follows the statement

89. STATEMENT:
Some animals are trees.
Some trees are birds.

CONCLUSIONS
A: All birds are lions.
B: All lions are monkeys,

1. Both conclusions A and B follow the statement

2. Neither conclusion A nor B follows the statement

3. Conclusion A only follows the statement

4. Conclusion B only follows the statement

90. STATEMENT:
Some pigeons are frogs.
All frogs are dogs.

CONCLUSIONS:
A: Some pigeons are dogs.
B: Some frogs are dogs

1. Both conclusions A and B follow the statement

2. Neither conclusion A nor B follows the statement

3. Conclusion A only follows the statement

4. Conclusion B only follows the statement

91. The total earnings of a firm is divided to A, B, C in the ratio of 1:2:4. If A gets 94,000 what is the difference between the earnings of B and C?

1. 2,84,000
2. 13,76,000
3. 94,000
4, 1,88,000

FRESHERS NOW

TSLPRB POLICE CONSTABLE PRELIMINARY 2016
TRANSPORT & EXPORT CONSTABLES
MEMORY BASED PAPER

92. In a class of 200 boys and 100 girls, 40% of the boys and 70% of the girls passed in a test. What is the per centage of successful students in the class?

1.60 2.40

3.55 4.50

93. A Cricketer scored an average of 82 runs in his last ten T20 matches. Had he scored a century in his last match instead of a 20 runs, what would have been his average of last ten matches?

1.90 2.85

3.84 4. 100

94. The difference between the ages of two persons A and B is 25. Five years ago, B's age was twice as that of A. What is the present age of A?

1.30 2.55

3.25 4.50

95. P does a work in 6 days and Q does the same work in 3 days. In how many days they together will do the same work?

1.2 2.3

3.4.5 4.9

96. Ravi purchased 20 dozen eggs at the rate of 50 per dozen. He sold 8 dozens at the rate of 60 per dozen, while two dezen eggs were broken in transit, the remaining were sold at the rate of 52 per dozen. How much profit he earned?

1.₹.480 2. ₹0 3. ₹.1000 4.₹.520

97. A, B are partners sharing at 3:4 ratio. If A gets a profit of 480 for his capital of 27,000, what is the capital of B?

1. 54,000 2.9,000

3. 27,000 4.36,000

98. What is the angle between 'Hours hand and 'Minutes hand' of a clock, when the' and time is 2.30?

1. 120° 2.180° 3. 105° 4.90°

99. What is the length of a room, if its breadth is 12 feet and the cost of flooring is Rs.1,344 at Rs.8 per square foot?

1.10 2.16

3. 12 4.14

100. A car travelled between two towns at 60 kmph for first one and half hour and at 80 kmph for the next two hours. If a train can travel same distance in 2 hours, what is the speed of the train in kmph?

1. 140 2.90

3. 125 4.250

101. If a sum of money at simple interest doubles in 5 years, it will become 4 times ……in years.

1.20 2.17

3.10 4.16

102. Choose the proper analogy
Pot: Clay:: Furniture:?

1. Timber 2. Carpenter

FRESHERS NOW

3. Chair 4. Table

103. If red is called yellow, blue is called pink, white is called black, then what is the colour of the sky?

1. Red 2. Pink

3. Yellow 4. Black

104. Pointing to a photograph, a woman said he is the only son of my mother's mother. How is the woman related to the man in the photo?

1. Sister 2. Aunt

3. Mother 4. Niece

105. Find the next number in the series 2, 12, 30, 56,

1.86 2.84

3.82 4.90

106. In a code language KITE is written as LKWI, then what should PALM be written as.

1. QBNP 3. QCNP

2. QBMN 4. QCOQ

107. In a class of 40 students, P is in 30th position from last and Q is in 20th position from first. How many are there between them?

1. 10 2.11

3.9 4.8

108. In a clock when time is 4.30, if the 'Hours hand' shows east direction, at what time it shows the south direction?

1.8.00 2. 7.30

3. 7.00 4. 6.30

109. A man facing east, after walking for 10 km turned to his right and walked for another 3 km. He again turned to his right and walked for another 6 km. How far is he now from starting point?

1.7 km 3.5 km

2.19 km 4.4 km

110. If January 1st of a year falls on Sunday. What is the day on 26th March, if that year is leap year?

1. Saturday 2. Tuesday

3. Monday 4. Sunday

111. The LCM of two numbers is 60 and the numbers are in 3:4 ratio. Find the difference of the numbers.

1.10 2.15

3.35 4.5

112. Find the lowest of the following 21/45,3/5,16/33, 1/2

1. 16/33 3. 21/45

2. 1/2 4. 3/5

113. In the code SM4#X5/B *A9BZK$BC8, how many letters proceeded by a symbol and followed by a digit?

1.2 2.1

3.4 4.3

FRESHERS NOW

TSLPRB POLICE CONSTABLE PRELIMINARY 2016
TRANSPORT & EXPORT CONSTABLES
MEMORY BASED PAPER

114. 153 is called an Armstrong number as the sum of the cubes of the digits of the numbers is the same number (i.e $1^3+5^3+3^3=153$). Find such other number from the following:

1.372 3.264

2.371 4.362

115.Simplify $3\frac{2}{3}+4\frac{3}{5}+5\frac{4}{15}$

1. $13\frac{2}{5}$ 2. $13\frac{1}{5}$

3. $13\frac{2}{3}$ 4. $13\frac{1}{3}$

116.

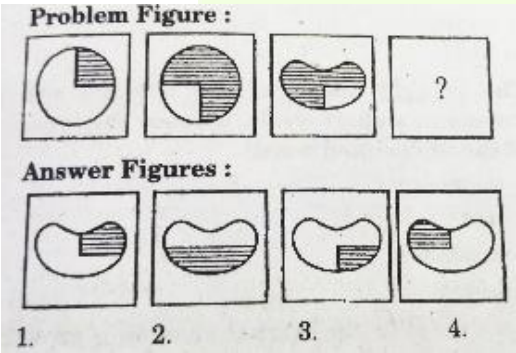

Complete the series in the problem figure with one of the given options.

117.

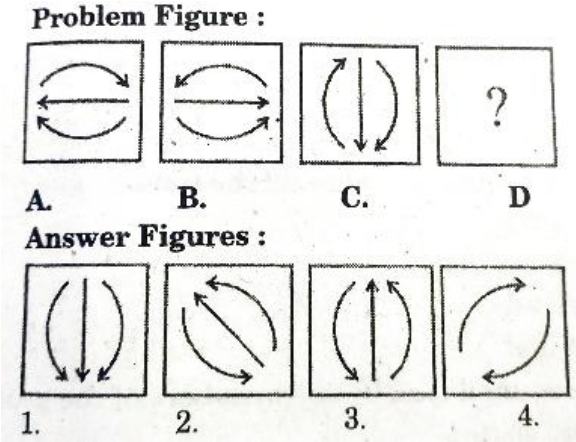

In the following question there is a definite relationship between figures A and B establish a similar relationship between figures C and D by selecting a suitable figure from the answer figures :

118.

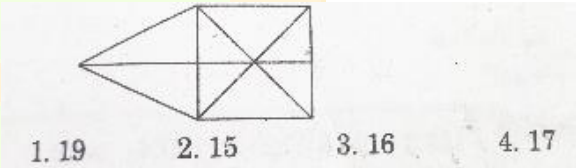

Find the no. of triangles in the given fig :

119.

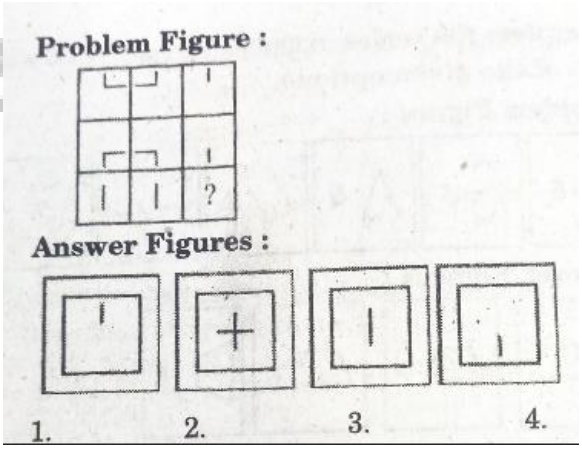

Select suitable figure from the four alternatives given that would complete the question figure matrix.

TSLPRB POLICE CONSTABLE PRELIMINARY 2016
TRANSPORT & EXPORT CONSTABLES
MEMORY BASED PAPER

120.

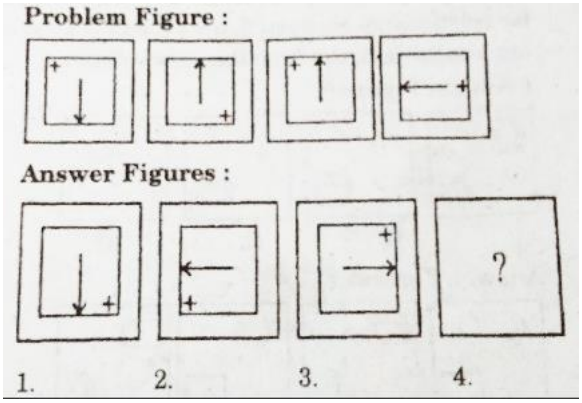

Complete the series in the problem figure with one of the given options:

121.

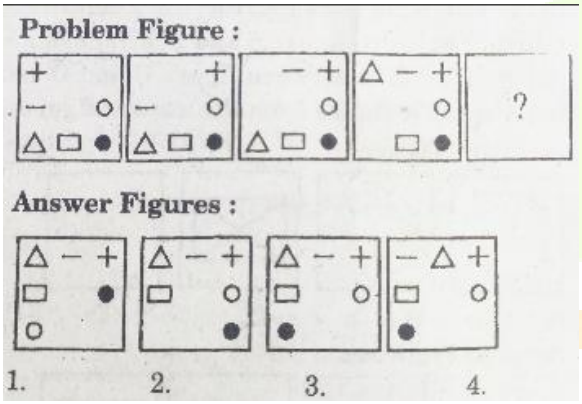

Complete the series in the problem figure with one of the given options.

122.

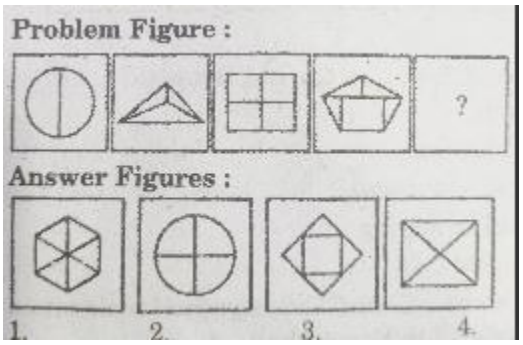

Complete the series in the problem figure with one of the given options.

123.

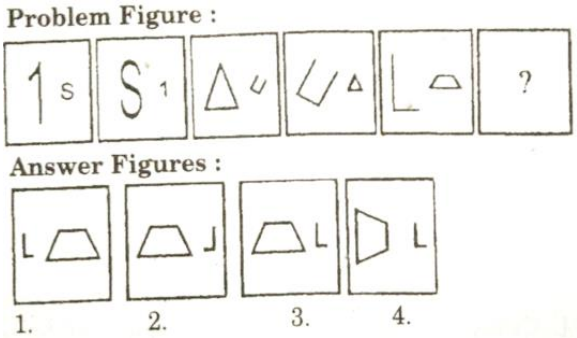

Complete the series in the problem figure with one of the given options.

124.

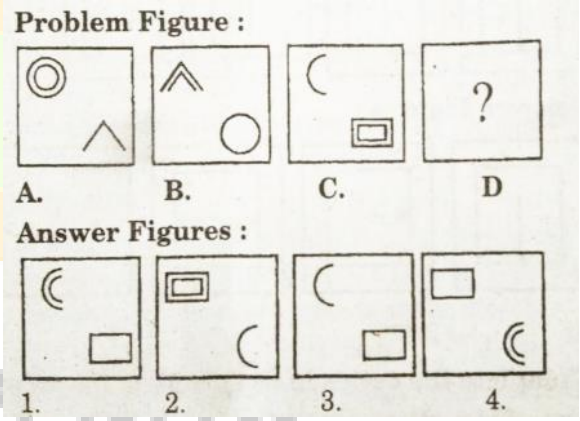

In the following question, there is a definite relationship between figures A and B, establish a similar relationship between figures C and D by selecting a suitable figure from the answer figures;

125.

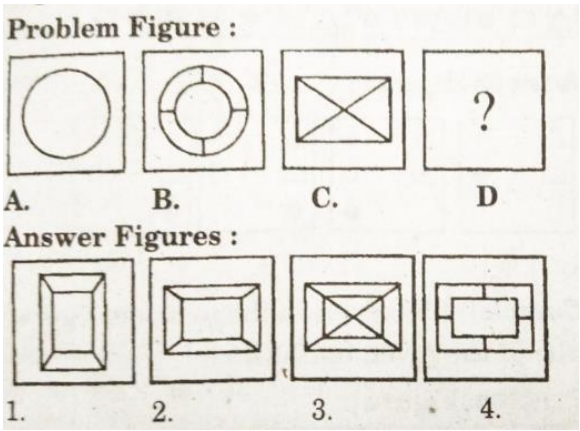

In the following question, there is a definite relationship between figures A and B, establish a similar relationship between figures C and D by selecting a suitable figure from the answer figures :

FRESHERS NOW

TSLPRB POLICE CONSTABLE PRELIMINARY 2016
TRANSPORT & EXPORT CONSTABLES
MEMORY BASED PAPER

126. When I first saw the old temple, I ….. into that locality.

1. just moved
2. Had just moved
3. will be moved
4. Moved

127. My aunt ……. In Chaitanyapuri ever since she relocated to Hyderabad.

1. Is living
2. Has been living
3. will be living
4. Was living

128. Could you …….out the tea please

1. pore
2. pour
3. pour
4. paw

129. I…… my bus to Bangalore last night.

1. missed
2. mess
3. messed
4.mist

130. The adverb form of 'brave' is

1. bravely
2. brave
3. none of these
4. bravery

131.The noun form of coordinate' is

1. coordinate
2. coordinating
3. none of these
4. coordination

132. My kids like potato fry, though I prefer them mashed.

1. complex
2. compound
3. compound-complex
4. simple

133. Nowadays, cost of education is increasing.

1. no article
2. a
3. an
4. the

134. The current status of the booking will be known in a short while. (choose the synonym of the underlined word)

1. electricity
2. past
3. uncommon
4. present

135. The domestic car market showed a growth of 50 percent for three consecutive years. (choose the antonym of the underlined word)

1. ensuing
2. sequential
3. discontinuous
4. successive

136. Let's talk about this over..... cup of coffee.

1. an
2. no article
3, a
4. the

FRESHERS NOW

TSLPRB POLICE CONSTABLE PRELIMINARY 2016
TRANSPORT & EXPORT CONSTABLES
MEMORY BASED PAPER

137. I can't stand ..... here all the time.

1. waiting 2. was waiting
3. waited 4. to wait

138. The council ..... by the members of the group.

1. was elected 2. will elect
3. had elected 4. elected

139. Animals like rabbits and…… Have short tails.

1. hare 2. airs
3. hares 4. hairs

140. The noun form of 'note' is…..

1. noticeable 2. notification
3. none of these 4. notify

141. I can play..... football.

1. a 3. an
2. the 4. no article

142. Let's have a cup of tea,…..

1. won't we? 2. shall we?
3. did we? 4. will we?

143. This is the ..... book that I have ever read.

1. most interesting 2. interesting
3. very interesting 4. more interesting

144. A city is ..... than a town.

1. bigger 2. more bigger
3. biggest 4. very big

145. Please answer the questions on the sheet..... to you.

1. provided 2. had been provided
3. was provided 4. providing

146. Most of the people working in this company are..... employees.

1. had satisfied 2. satisfied
3. was satisfied 4. satisfying

147. He thought of completing the course by.....online.

1. to study 2. studying
3. was studying 4. study

148. ..... stress on employees due to long working hours was discussed in the meeting.

1. Increased 2. To increase
3. Increasing 4. Increase

149. An identity tag to me at the entrance of the building.

1. was given 2. Gave
3. had given 4. Given

FRESHERS NOW

TSLPRB POLICE CONSTABLE PRELIMINARY 2016
TRANSPORT & EXPORT CONSTABLES
MEMORY BASED PAPER

150. My grandfather is being ..... after by a professional nurse.

1. looked 2. look

3. had looked 4. looking.

Answers

1.1 2.4 3.4 4.4 5.2 6.2 7.1 8. 2 9.4 10.1 11.4 12.4 13.1 14.4 15.1 16.4 17.1

18.2 19.2 20.3 21.3 22.4 23.2 24.1 25.4 26.4 27.3 28.2 29.4 30.1 31.4 32.2

33.2 34.4 35.4 36.1 37.2 38.2 39.4 40.1 41.4 42.1 43.3 44.2 45.1 46.4 47.2

48.3 49.4 50.4 51.3 52.4 53.4 54.1 55.2 56.4 57.4 58.1 59.2 60.3 61.1 62.2

63.1 64.3 65.2 66.2 67.1 68.3 69.2 70.2 71.1 72.1 73.2 74.4 75.1 76.2 77.1

78.4 79.4 80.1 81.1 82.2 83.1 84.2 85.1 86.2 87.4 88.3 89.4 90.1 91.3 92.1

93.4 94.2 95.2 96.1 97.1 98.1 99.2 100.2 101.3 102.4 103.4 104.1 105.4

106.1 107.2 108.3 109.1 110.1 111.4 112.1 113.3 114.4 115.- 116.4 117.4

118.3 119.1 120.3 121.3 122.2 123.3 124.3 125.1 126.4 127.2 128.3 129.1

130.1 131.4 132.1 133.4 134.4 135.3 136.3 137.1 138.1 139.4 140.2 141.4

142.2 143.1 144.1 145.1 146.2 147.2 148.1 149.1 150.1

FRESHERS NOW