FRESHERS NOW

SSC CGL

Previous Year Paper

2021 Tier-I
(Held On 11 April 2022 Shift 1)
English

Freshersnow

Combined Graduate Level Examination 2021 Tier - I

Roll Number	
Candidate Name	
Venue Name	
Exam Date	11/04/2022
Exam Time	9:00 AM - 10:00 AM
Subject	CGLE 2021 Tier I

Section : **General Intelligence and Reasoning**

Q.1 Select the correct option that indicates the arrangement of the given words in the order in which they appear in an English dictionary

1. Petitionary
2. Petitioning
3. Petition
4. Petitioners
5. Petitioned

Ans
✗ 1. 3, 1, 4, 5, 2
✓ 2. 3, 1, 5, 4, 2
✗ 3. 4, 1, 2, 3, 5
✗ 4. 1, 2, 3, 4, 5

Question ID : **65497844585**
Status : **Answered**
Chosen Option : **1**

Q.2

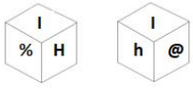

Six letters and symbols, H, h, I, @, % and $, are written on the different faces of a dice. Two positions of this dice are shown. Select the letter or symbol that will be on the face opposite to the one having 'H'.

Ans
✓ 1. @
✗ 2. $
✗ 3. %
✗ 4. h

Question ID : **65497842383**
Status : **Answered**
Chosen Option : **4**

Freshersnow

Q.3 Select the number from among the given options that can replace the question mark (?) in the following series.

5, 18, 70, 278, ?

Ans
1. 328
2. 298
3. 592
4. 1110 ✔

Question ID : **65497842375**
Status : **Not Answered**
Chosen Option : **--**

Q.4 Select the option that is related to the third term in the same way as the second term is related to the first term.

BACTERIA : EXFWBUFX :: WOUNDS : ?

Ans
1. ZLSQFW
2. ZLRQGV ✔
3. YLRQFV
4. ZRXQGV

Question ID : **65497843679**
Status : **Answered**
Chosen Option : **2**

Q.5 If '@' means 'addition', '%' means 'multiplication', '$' means 'division' and '#' means 'subtraction', then find the value of the following expression.

29 @ 128 $ 16 % 7 # 22

Ans
1. 47
2. 58
3. 63 ✔
4. 23

Question ID : **65497842380**
Status : **Answered**
Chosen Option : **3**

Q.6 Select the number from among the given options that can replace the question mark (?) in the following series.

237, 196, 155, 114, ?

Ans
1. 98
2. 73 ✔
3. 64
4. 47

Question ID : **65497842273**
Status : **Answered**
Chosen Option : **2**

Freshersnow

Q.7 **In a certain language, CHHAPAK is coded as DJKEUGR. How will MALANGA be coded in that language?**

Ans

✗ 1. NCEOSMC

✗ 2. NCOCMSC

✗ 3. NCOCSMC

✓ 4. NCOESMH

Question ID : **65497844600**
Status : **Answered**
Chosen Option : **4**

Q.8 **Select the option that is related to the third number in the same way as the second number is related to the first number.**

223 : 350 :: 519 : ?

Ans

✓ 1. 736

✗ 2. 687

✗ 3. 654

✗ 4. 645

Question ID : **65497843487**
Status : **Not Answered**
Chosen Option : **--**

Freshersnow

Q.9

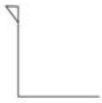

Select the option in which the given figure is embedded (rotation is NOT allowed).

Ans

✗ 1.

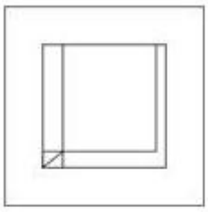

✗ 2.

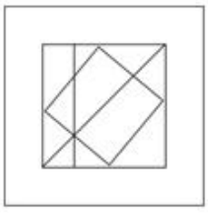

✓ 3.

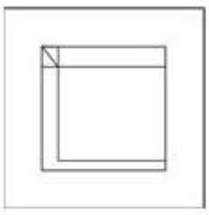

✗ 4.

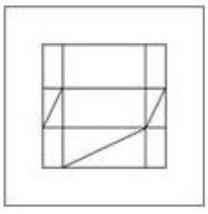

Question ID : **65497842283**
Status : **Answered**
Chosen Option : **3**

Freshersnow

Q.10

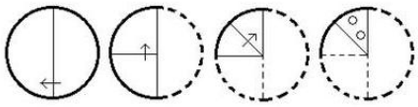

The sequence of folding a piece of paper and the manner in which the folded paper has been cut is shown in the following figures. How would this paper look when unfolded?

Ans

✗ 1.

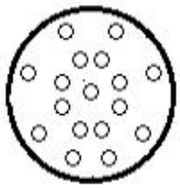

✗ 2.

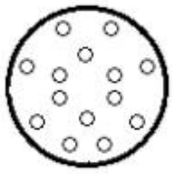

✓ 3.

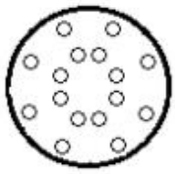

✗ 4.

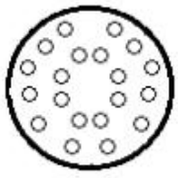

Question ID : **65497843497**
Status : **Answered**
Chosen Option : **3**

Q.11 Study the given pattern carefully and select the number from among the given options that can replace the question mark (?) in it.

48 63 56
42 18 8 45 15 21 51 ? 8
14 9 17

Ans

✗ 1. 18

✗ 2. 17

✓ 3. 21

✗ 4. 19

Question ID : **65497842277**
Status : **Not Answered**
Chosen Option : **--**

Freshersnow

Q.12

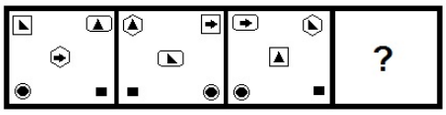

Select the figure from among the given options that can replace the question mark (?) in the following series.

Ans

✗ 1.
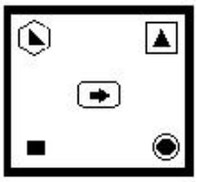

✓ 2.
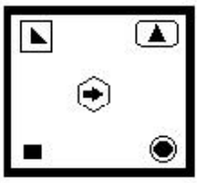

✗ 3.
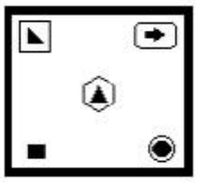

✗ 4.
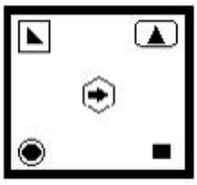

Question ID : **65497843089**
Status : **Answered**
Chosen Option : **1**

Q.13 Four letter-clusters have been given, out of which three are alike in some manner and one is different. Select the letter-cluster that is different.

Ans

✗ 1. PMN

✓ 2. GTQ

✗ 3. SPK

✗ 4. JGT

Question ID : **65497842264**
Status : **Answered**
Chosen Option : **4**

Freshersnow

Q.14 Mohit and Sudesh bought pens and notebooks from the same shop. Mohit bought 3 pens and 6 notebooks by paying an amount of ₹180. Sudesh bought 5 pens and 2 notebooks by paying an amount of ₹116. How much did Mohit spend on buying notebooks?

Ans
1. ₹84
2. ₹115
3. ₹138
4. ₹122

Question ID : **65497843690**
Status : **Answered**
Chosen Option : **3**

Q.15 Select the letter-cluster from among the given options that can replace the question mark (?) in the following series.

TSF, RPJ, PMN, NJR, ?

Ans
1. LGN
2. KGU
3. LGV
4. JFV

Question ID : **65497842363**
Status : **Answered**
Chosen Option : **3**

Q.16 Read the given statements and conclusions carefully. Assuming that the information given in the statements is true, even if it appears to be at variance with commonly known facts, decide which of the given conclusions logically follow(s) from the statements.

Statements:
All flowers are beautiful.
Vaidehi is beautiful.

Conclusions:
I. Vaidehi is a flower.
II. Some beautiful are flowers.

Ans
1. Only conclusion I follows.
2. Only conclusion II follows.
3. Both the conclusions follow.
4. Either conclusion I or II follows.

Question ID : **65497842373**
Status : **Answered**
Chosen Option : **2**

Freshersnow

Q.17 **Saloni is the daughter of the only son of Kartik. Nirupama is the mother of Deepak. Yamini's only son, Ankit, is married to Nirupama. Kartik is the paternal grandfather of Deepak. How is Kartik related to Ankit?**

Ans

✗ 1. Brother

✗ 2. Son

✓ 3. Father

✗ 4. Paternal uncle

Question ID : **65497843078**
Status : **Answered**
Chosen Option : **3**

Q.18 Gaurav exits from the backdoor of his north-facing house and walks 25 m straight, then he takes a left turn and walks 36 m, then he turns left and walks 47 m. He turns left again and walks 36 m. How far and in which direction is he from his house now?

Ans

✓ 1. 22 m, North

✗ 2. 11 m, North

✗ 3. 22 m, South

✗ 4. 11 m, South

Question ID : **65497843492**
Status : **Answered**
Chosen Option : **3**

Q.19 Select the correct water image of the given combination of letters.

D F N Z S R

Ans

✗ 1. 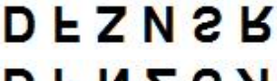

✗ 2. 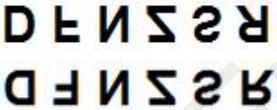

✗ 3. 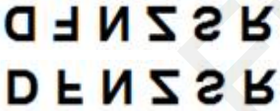

✓ 4. 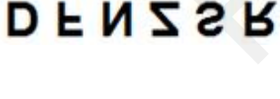

Question ID : **65497843092**
Status : **Answered**
Chosen Option : **4**

Freshersnow

Q.20

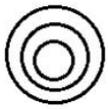

Select the set of classes the relationship among which is best illustrated by the following Venn diagram.

Ans

✗ 1. Fathers, Brothers, Males

✗ 2. Mothers, Aunts, Doctors

✗ 3. Literates, Engineers, Farmers

✓ 4. Grandfathers, Fathers, Males

Question ID : **65497843700**
Status : **Answered**
Chosen Option : **4**

Q.21 **Select the combination of letters that when sequentially placed in the blanks of the given series will complete the series.**

_ Z _ C _ L Z _ C _ L _ X _ V L _ _ _ V

Ans

✗ 1. L, X, V, V, X, C, C, X, Z, Z

✗ 2. L, X, C, X, V, C, Z, C, Z, C

✗ 3. X, Z, L, X, V, Z, C, C, C, L

✓ 4. L, X, V, X, V, Z, C, Z, X, C

Question ID : **65497844603**
Status : **Answered**
Chosen Option : **4**

Q.22 **Select the correct combination of mathematical signs that can sequentially replace the * signs and balance the given equation.**

60 * 48 * 36 * 6 * 15 * 53

Ans

✓ 1. +, ÷, ×, −, =

✗ 2. +, ÷, −, ×, =

✗ 3. ÷, +, ×, −, =

✗ 4. ×, ÷, +, −, =

Question ID : **65497843086**
Status : **Answered**
Chosen Option : **1**

Q.23 **Amit, Gaurav, Hatim, Varun, Yukti and Zaid are sitting in a straight line, all facing the north. Gaurav is fourth to the left of Amit. Yukti is sitting at one corner. Hatim is fourth to the left of Yukti. Zaid is third to the right of Gaurav. Who is sitting at the second place to the left of Zaid?**

Ans

✗ 1. Yukti

✗ 2. Varun

✓ 3. Hatim

✗ 4. Amit

Question ID : **65497843079**
Status : **Answered**
Chosen Option : **3**

Freshersnow

Q.24 **In a certain code language, 'CROWD' is coded as 23415924 and 'TRHICK' is coded as 162491997. How will 'FRUGAL' be coded in that language?**

Ans
✗ 1. 1221021186
✗ 2. 1226761821
✗ 3. 1521012291
✓ 4. 1512021921

Question ID : **65497843479**
Status : **Not Answered**
Chosen Option : **--**

Q.25 **In a certain code language, 6219 means 'Sachin is a cricketer' and 2646 means 'He played from Mumbai'. Which of the following is the code for 'Mumbai is very famous'?**

Ans
✗ 1. 7945
✗ 2. 2458
✓ 3. 6246
✗ 4. 6285

Question ID : **65497842268**
Status : **Answered**
Chosen Option : **3**

Section : **General Awareness**

Q.1 **The British East India Company captured Pondicherry (Puducherry) from the French in the year _____.**

Ans
✗ 1. 1674
✗ 2. 1699
✗ 3. 1738
✓ 4. 1761

Question ID : **65497842301**
Status : **Answered**
Chosen Option : **1**

Q.2 **Who among the following Rajput rulers defeated Muhammad Ghori in the First Battle of Tarain in 1191 AD?**

Ans
✗ 1. Maldeo Rathore
✗ 2. Rana Kumbha
✓ 3. Prithviraj Chauhan
✗ 4. Bappa Rawal

Question ID : **65497843515**
Status : **Answered**
Chosen Option : **3**

Freshersnow

Q.3 The allocation towards health and well-being was increased by _____ over the previous year in Union Budget 2021-22.

Ans
1. 140%
2. 125%
3. 137%
4. 100%

Question ID : **65497843099**
Status : **Answered**
Chosen Option : **3**

Q.4 Which of the following is also known as the 'White Mountain'?

Ans
1. Cho Oyu
2. Lhotse
3. Dhaulagiri I
4. Makalu

Question ID : **65497842400**
Status : **Not Answered**
Chosen Option : **--**

Q.5 Pneumatophores are specialised _____ in hydrophytes.

Ans
1. fruits
2. roots
3. flowers
4. seeds

Question ID : **65497842293**
Status : **Answered**
Chosen Option : **2**

Q.6 Which of the following is an Indirect Tax in India?

Ans
1. Goods and Services Tax
2. Corporation Tax
3. Income Tax
4. Capital Gains Tax

Question ID : **65497843501**
Status : **Answered**
Chosen Option : **2**

Freshersnow

Q.7 Which of the following statements is/are correct?

I.Only marketed goods are considered while estimating Gross Domestic Product (GDP).
II. The work done by a woman at her home is outside the purview of Gross Domestic Product.
III. In estimating GDP, only final goods and services are considered.

Ans
1. Only I and III
2. Only II
3. I, II and III
4. Only II and III

Question ID : **65497843704**
Status : **Not Answered**
Chosen Option : **--**

Q.8 _____ was an important port city in ancient India.

Ans
1. Tamralipti
2. Ahichhatra
3. Champa
4. Shravasti

Question ID : **65497842403**
Status : **Answered**
Chosen Option : **4**

Q.9 With which of the following oceans would you associate the 'Ring of Fire'?

Ans
1. Pacific
2. Indian
3. Atlantic
4. Arctic

Question ID : **65497842300**
Status : **Answered**
Chosen Option : **1**

Q.10 Who among the following became the Chief Minister of Uttarakhand in March 2021?

Ans
1. Madan Kaushik
2. Dhan Singh Rawat
3. BC Khanduri
4. Tirath Singh Rawat

Question ID : **65497843112**
Status : **Answered**
Chosen Option : **2**

Fresherslnow

Q.11 In which of the following states/union territories was an election NOT held during March-April 2021?

Ans
1. West Bengal
2. Bihar
3. Tamil Nadu
4. Puducherry

Question ID : **65497843720**
Status : **Not Answered**
Chosen Option : **--**

Q.12 Who among the following is the author of the book 'The Secret of the Veda'?

Ans
1. Swami Vivekananda
2. Annie Besant
3. Sri Aurobindo
4. J Krishnamurti

Question ID : **65497843517**
Status : **Not Answered**
Chosen Option : **--**

Q.13 Which of the following teams won the Indian Super League 2020-21?

Ans
1. Kerala Blasters FC
2. ATK Mohun Bagan
3. Mumbai City FC
4. NorthEast United FC

Question ID : **65497842411**
Status : **Not Answered**
Chosen Option : **--**

Q.14 The theme for International Mother Earth Day, 2021 was '_____'.

Ans
1. Climate Action
2. Restore our Earth
3. End Plastic Pollution
4. Protect our Species

Question ID : **65497842393**
Status : **Answered**
Chosen Option : **2**

Freshersnow

Q.15 Which of the following Amendments of the Constitution of India added a new fundamental duty under Article 51-A?

Ans
1. Eighty-Seventh Amendment Act, 2003
2. Eighty-Eighth Amendment Act, 2003
3. Eighty-Sixth Amendment Act, 2002
4. Eighty-Fifth Amendment Act, 2001

Question ID : **65497843519**
Status : **Not Answered**
Chosen Option : **--**

Q.16 At least _____ of the carbon dioxide fixation on earth is carried out by algae through photosynthesis.

Ans
1. a quarter
2. one-tenth
3. one-third
4. a half

Question ID : **65497843506**
Status : **Answered**
Chosen Option : **4**

Q.17 A Ghatam is a _____.

Ans
1. small handheld drum that resembles a tambourine
2. percussion instrument made of leather and jackwood
3. large, narrow-mouthed earthenware pot used as a percussion instrument
4. wind instrument made of wood and metal

Question ID : **65497842287**
Status : **Answered**
Chosen Option : **3**

Q.18 Tribes of the Nicobar Islands pay their respects to the departed soul of the head of the family during the _____.

Ans
1. Ossuary Feast
2. Jagaddhatri Puja
3. Kalpataru Utsav
4. Ganjan Festival

Question ID : **65497842389**
Status : **Answered**
Chosen Option : **2**

FRESHERS NOW
Freshersnow

Q.19 Which of the following days is celebrated as 'World Water Day'?

Ans
1. 18 February
2. 29 March
3. 22 March
4. 5 April

Question ID : **65497843106**
Status : **Answered**
Chosen Option : **4**

Q.20 In which year was the 'Lotteries Regulation Act' passed?

Ans
1. 1991
2. 1993
3. 1999
4. 1998

Question ID : **65497843116**
Status : **Not Answered**
Chosen Option : **--**

Q.21 The numerical taxonomy of plants is based on which of the following?

Ans
1. All observable characteristics
2. Chemical constituents
3. Structure
4. Chromosome number

Question ID : **65497843709**
Status : **Answered**
Chosen Option : **4**

Q.22 According to Ramsar Convention, which of the following is World Wetlands Day?

Ans
1. 2nd February
2. 15th January
3. 19th December
4. 18th March

Question ID : **65497843711**
Status : **Answered**
Chosen Option : **1**

Q.23 The former Spanish footballer, Antonio Lopez Habas, was the coach at the Hero ISL 2020-21 of which of the following football teams?

Ans
1. FC Goa
2. ATK Mohun Bagan
3. Kerala Blasters
4. SC East Bengal

Question ID : **65497843725**
Status : **Not Answered**
Chosen Option : **--**

Freshersnow

Q.24 On which day was the National Emblem of India adopted?

Ans
✗ 1. 15th August 1947
✗ 2. 26th January 1959
✓ 3. 26th January 1950
✗ 4. 15th August 1952

Question ID : **65497842309**
Status : **Answered**
Chosen Option : **3**

Q.25 _____ is reducing the degree or intensity of, or eliminating, pollution.

Ans
✗ 1. Aeration
✗ 2. Aerosol
✗ 3. Absorption
✓ 4. Abatement

Question ID : **65497843104**
Status : **Answered**
Chosen Option : **3**

Section : **Quantitative Aptitude**

Q.1 The average weight of P and his three friends is 55 kg. If P is 4 kg more than the average weight of his three friends, what is P's weight (in kg)?

Ans
✗ 1. 60
✗ 2. 54
✓ 3. 58
✗ 4. 62

Question ID : **65497843123**
Status : **Answered**
Chosen Option : **2**

Q.2 A sold a mobile phone to B at a gain of 25% and B sold it to C at a loss of 10%. If C paid ₹5,625 for it, how much did A pay (in ₹) for the phone?

Ans
✗ 1. 4,500
✗ 2. 4,800
✗ 3. 5,100
✓ 4. 5,000

Question ID : **65497843126**
Status : **Answered**
Chosen Option : **4**

Freshersnow

Q.3 The angle of elevation of the top of an unfinished tower at a point distant 78 m from its base is 30°. How much higher must the tower be raised (in m) so that the angle of elevation of the top of the finished tower at the same point will be 60°?

Ans

✔ 1. $52\sqrt{3}$

✘ 2. $26\sqrt{3}$

✘ 3. 80

✘ 4. $78\sqrt{3}$

Question ID : **65497843746**
Status : **Answered**
Chosen Option : **4**

Q.4 A motorboat whose speed is 20 km/h in still water takes 30 minutes more to go 24 km upstream than to cover the same distance downstream. If the speed of the boat in still water is increased by 2 km/h, then how much time will it take to go 39 km downstream and 30 km upstream?

Ans

✘ 1. 2 h 50 m

✔ 2. 3 h 10 m

✘ 3. 3 h 40 m

✘ 4. 2 h 40 m

Question ID : **65497843534**
Status : **Not Answered**
Chosen Option : **--**

Q.5 If $4sin^2\theta = 3(1+cos\theta)$, $0° < \theta < 90°$, then what is the value of $(2tan\theta + 4sin\theta - sec\theta)$?

Ans

✘ 1. $4\sqrt{15}$ - 3

✔ 2. $3\sqrt{15}$ - 4

✘ 3. $15\sqrt{3} + 3$

✘ 4. $15\sqrt{3} - 4$

Question ID : **65497843542**
Status : **Answered**
Chosen Option : **4**

Q.6 Find the greatest number 23a68b, which is divisible by 3 but NOT divisible by 9.

Ans

✘ 1. 238689

✔ 2. 239685

✘ 3. 239688

✘ 4. 237687

Question ID : **65497842413**
Status : **Answered**
Chosen Option : **4**

Freshersnow

Q.7 Some students (only boys and girls) from different schools appeared for an Olympiad exam. 20% of the boys and 15% of the girls failed the exam. The number of boys who passed the exam was 70 more than that of the girls who passed the exam'. A total of 90 students failed. Find the number of students that appeared for the exam.

Ans
✗ 1. 350
✗ 2. 420
✗ 3. 400
✓ 4. 500

Question ID : **65497842418**
Status : **Answered**
Chosen Option : **2**

Q.8 If $(x + 6y) = 8$, and $xy = 2$, where $x > 0$, what is the value of $(x^3 + 216y^3)$?

Ans
✗ 1. 476
✗ 2. 368
✓ 3. 224
✗ 4. 288

Question ID : **65497843132**
Status : **Not Answered**
Chosen Option : **--**

Q.9 In a ΔABC, points P, Q and R are taken on AB, BC and CA, respectively, such that BQ = PQ and QC = QR. If $\angle BAC = 75°$, what is the measure of $\angle PQR$ (in degrees)?

Ans
✗ 1. 75
✗ 2. 50
✓ 3. 30
✗ 4. 40

Question ID : **65497843137**
Status : **Answered**
Chosen Option : **3**

Q.10 A can finish a piece of the work in 16 days and B can finish it in 12 days. They worked together for 4 days and then A left. B finished the remaining work. For how many total number of days did B work to finish the work completely?

Ans
✗ 1. 6
✗ 2. 4
✗ 3. 8
✓ 4. 9

Question ID : **65497843129**
Status : **Answered**
Chosen Option : **3**

Freshersnow

Q.11 The value of $\frac{sin23°cos67° + sec52°sin38° + cos23°sin67° + cosec52°cos38°}{cosec^2 20° - tan^2 70°}$ is:

Ans

✗ 1. 0

✗ 2. 4

✓ 3. 3

✗ 4. 2

Question ID : **65497843139**
Status : **Answered**
Chosen Option : **2**

Q.12 LCM of two numbers is 56 times their HCF, with the sum of their HCF and LCM being 1710. If one of the two numbers is 240, then what is the other number?

Ans

✓ 1. 210

✗ 2. 171

✗ 3. 57

✗ 4. 1680

Question ID : **65497843727**
Status : **Not Answered**
Chosen Option : **--**

Q.13

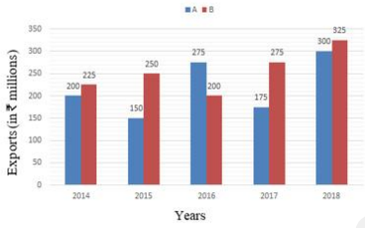

The following bar graph shows exports of cars of type A and B (in ₹ millions) from 2014 to 2018.

What is the ratio of the total exports of cars of type A in 2014 and 2017 to the total exports of cars of type B in 2015 and 2016?

Ans

✓ 1. 5 : 6

✗ 2. 3 : 2

✗ 3. 10 : 9

✗ 4. 11 : 10

Question ID : **65497842840**
Status : **Answered**
Chosen Option : **1**

Freshersnow

Q.14 A certain sum is deposited for 4 years at a rate of 10% per annum on compound interest compounded annually. The difference between the interest at the end of 2 years and that at the end of 4 years is ₹5,082. Find the sum (in ₹).

Ans

✔ 1. 20,000

✘ 2. 10,164

✘ 3. 50,820

✘ 4. 25,500

Question ID : **65497842320**
Status : **Not Answered**
Chosen Option : **--**

Q.15 An equilateral triangle ABC is inscribed in a circle with centre O. D is a point on the minor arc BC and $\angle CBD = 40°$.
Find the measure of $\angle BCD$.

Ans

✘ 1. 40°

✘ 2. 30°

✘ 3. 50°

✔ 4. 20°

Question ID : **65497842428**
Status : **Answered**
Chosen Option : **1**

Q.16 The lengths of the three sides of a right-angled triangle are (x – 1) cm, (x + 1) cm and (x + 3) cm, respectively. The hypotenuse of the right-angled triangle (in cm) is:

Ans

✘ 1. 6

✘ 2. 12

✘ 3. 7

✔ 4. 10

Question ID : **65497843540**
Status : **Answered**
Chosen Option : **3**

Freshersnow

Q.17

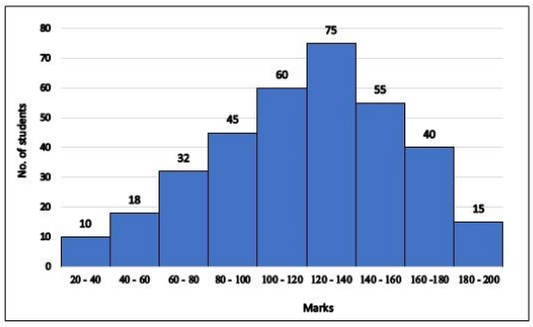

The given histogram represents the marks of students in Mathematics test of a certain class.
The total number of students is 350.
Study the graph and answer the question that follows.

What is the ratio of the total number of students who scored 140 marks and above to the total number of students who scored marks between 60 to 120?

Ans
✗ 1. 11 : 9
✗ 2. 9 : 11
✓ 3. 110 : 137
✗ 4. 137 : 110

Question ID : **65497843345**
Status : **Answered**
Chosen Option : **3**

Q.18 The ratio of the monthly incomes of A and B is 11 : 13 and the ratio of their expenditures is 9 : 11. If both of them manage to save ₹4,000 per month, then find the difference in their incomes (in ₹).

Ans
✓ 1. 4,000
✗ 2. 2,500
✗ 3. 3,000
✗ 4. 3,200

Question ID : **65497843531**
Status : **Not Answered**
Chosen Option : **--**

Q.19 A solid cube of side 8 cm is dropped into a rectangular container of length 16 cm, breadth 8 cm and height 15 cm which is partly filled with water. If the cube is completely submerged, then the rise of water level (in cm) is:

Ans
✗ 1. 6
✓ 2. 4
✗ 3. 2
✗ 4. 5

Question ID : **65497843131**
Status : **Answered**
Chosen Option : **2**

FRESHERS NOW
Fresherslnow

Q.20

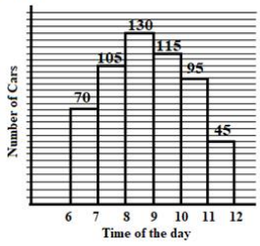

The number of cars passing the road near a colony from 6 am to 12 noon has been shown in the following histogram.

What is the ratio of the number of cars passed between 6 am and 8 am to the number of cars passed between 9 am and 11 am?

Ans

✗ 1. 7 : 4

✗ 2. 21 : 19

✗ 3. 14 : 23

✓ 4. 5 : 6

Question ID : **65497842336**
Status : **Answered**
Chosen Option : **4**

Q.21 An item costs ₹400. During a festival sale, a company offers a sale discount that offers x% off on its regular price along with a discount coupon of 10%. The price of the item after using both the sale discount and the discount coupon, is ₹216. What is the value of x?

Ans

✗ 1. 30

✓ 2. 40

✗ 3. 35

✗ 4. 25

Question ID : **65497843225**
Status : **Not Answered**
Chosen Option : **--**

Q.22 If $x + y + 3 = 0$, then find the value of $x^3 + y^3 - 9xy + 9$.

Ans

✗ 1. -36

✓ 2. -18

✗ 3. 36

✗ 4. 18

Question ID : **65497843537**
Status : **Answered**
Chosen Option : **4**

FRESHERS NOW
Freshersnow

Q.23 AB is a diameter of a circle with centre O. A tangent is drawn at point A. C is a point on the circle such that BC produced meets the tangent at P. If $\angle APC = 62°$, then find the measure of the minor arc AC.

Ans

✗ 1. $31°$

✗ 2. $62°$

✓ 3. $28°$

✗ 4. $56°$

Question ID : **65497842326**
Status : **Answered**
Chosen Option : **3**

Q.24

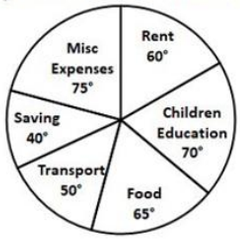

Monthly expenditure of a family on different heads is shown in the following pie chart.

The amount spent on Children Education, Transport and Rent is what percentage of the total earnings?

Expenditure on different Heads

Ans

✓ 1. 50%

✗ 2. 45%

✗ 3. 55%

✗ 4. 40%

Question ID : **65497843748**
Status : **Answered**
Chosen Option : **2**

Q.25 Find the value of the following expression:

$372 \div 56 \times 7 - 5 + 2$

Ans

✗ 1. 58

✓ 2. $43\frac{1}{2}$

✗ 3. $-2\frac{95}{98}$

✗ 4. $2\frac{93}{98}$

Question ID : **65497843728**
Status : **Not Answered**
Chosen Option : **--**

Section : **English Comprehension**

Freshersnow

Q.1 **Select the most appropriate meaning of the given idiom.**

Be hard up

Ans
✗ 1. Find it very difficult to wake up early
✓ 2. Have very little money
✗ 3. Unable to calculate
✗ 4. Have difficulty in climbing stairs

Question ID : **65497842458**
Status : **Answered**
Chosen Option : **2**

Q.2 **The following sentence has been divided into parts. One of them may contain an error. Select the part that contains the error from the given options. If you don't find any error, mark 'No error' as your answer.**

It was / the very well-directed film / and we enjoyed it.

Ans
✗ 1. It was
✗ 2. No error
✓ 3. the very well-directed film
✗ 4. and we enjoyed it

Question ID : **65497843551**
Status : **Answered**
Chosen Option : **2**

Q.3 **The following sentence has been split into four segments. Identify the segment that contains a grammatical error.**

Every / curious child / want to / rip open a toy.

Ans
✗ 1. rip open a toy
✓ 2. want to
✗ 3. curious child
✗ 4. Every

Question ID : **65497843751**
Status : **Answered**
Chosen Option : **2**

Q.4 **Select the most appropriate synonym of the given word.**

Avert

Ans
✗ 1. Face
✗ 2. Permit
✗ 3. Confront
✓ 4. Prevent

Question ID : **65497843566**
Status : **Answered**
Chosen Option : **4**

Freshersnow

Q.5 **Select the option that expresses the given sentence in direct speech.**

He asked me when I had booked the flight tickets.

Ans
✔ 1. He said to me, "When did you book the flight tickets?"
✘ 2. He said to me, "When are you booking the flight tickets?"
✘ 3. He said to me, "When do you book the flight tickets?"
✘ 4. He said to me, "When you had book the flight tickets?"

Question ID : **65497842349**
Status : **Answered**
Chosen Option : **4**

Q.6 **Select the most appropriate option that can substitute the underlined segment in the given sentence. If there is no need to substitute it, select 'No substitution required'.**

The authorities <u>are assured</u> the people that they will look into the matter.

Ans
✘ 1. have been assured
✘ 2. No substitution required
✘ 3. has assured
✔ 4. have assured

Question ID : **65497842451**
Status : **Answered**
Chosen Option : **4**

Q.7 **The following sentence has been divided into parts. One of them may contain a grammatical error. Select the part that contains the error from the given options. If you don't find any error, mark 'No error' as your answer.**

If the economy fails / this year it reflect badly / on the government.

Ans
✘ 1. No error
✘ 2. on the government
✔ 3. this year it reflect badly
✘ 4. If the economy fails

Question ID : **65497842340**
Status : **Answered**
Chosen Option : **3**

Q.8 **The following sentence has been split into segments. One of them may contain an error. Identify the segment that contains a grammatical error. If you don't find any error, mark 'No error' as your answer.**

No one were / present when I / entered the hall.

Ans
✘ 1. present when I
✔ 2. No one were
✘ 3. No error
✘ 4. entered the hall

Question ID : **65497842236**
Status : **Answered**
Chosen Option : **2**

Freshersnow

Q.9 **Select the option that can be used as a one-word substitute for the given group of words.**

The study of earthquakes

Ans
✗ 1. Geography
✓ 2. Seismology
✗ 3. Topography
✗ 4. Geology

Question ID : **65497843571**
Status : **Answered**
Chosen Option : **2**

Q.10 **Select the most appropriate option to fill in the blank.**

The increasing concerns about climate change point to the need for enhanced efforts towards _____ sustained growth.

Ans
✗ 1. to achieve
✗ 2. achieve
✗ 3. achieved
✓ 4. achieving

Question ID : **65497843170**
Status : **Answered**
Chosen Option : **4**

Q.11 **Select the INCORRECTLY spelt word.**

Ans
✗ 1. Circuit
✗ 2. Genuine
✗ 3. Manners
✓ 4. Tution

Question ID : **65497843573**
Status : **Answered**
Chosen Option : **4**

Q.12 **Select the most appropriate ANTONYM of the given word.**

Raze

Ans
✗ 1. Comfort
✗ 2. Ease
✗ 3. Ruin
✓ 4. Build

Question ID : **65497842456**
Status : **Answered**
Chosen Option : **1**

Freshersnow

Q.13 Select the most appropriate synonym of the given word.

Retaliate

Ans
✗ 1. Facilitate
✗ 2. Rotate
✗ 3. Clap
✓ 4. react

Question ID : **65497843766**
Status : **Answered**
Chosen Option : **4**

Q.14 Select the option that can be used as a one-word substitute for the given group of words.

To walk aimlessly

Ans
✓ 1. Amble
✗ 2. Sprint
✗ 3. Crawl
✗ 4. Slither

Question ID : **65497843168**
Status : **Answered**
Chosen Option : **4**

Q.15 Select the option that expresses the given sentence in passive voice.

She handles all tasks efficiently.

Ans
✓ 1. All tasks are handled efficiently by her.
✗ 2. All tasks were handled efficiently by her.
✗ 3. All tasks have been handled efficiently by her.
✗ 4. All tasks are being handled efficiently by her.

Question ID : **65497843755**
Status : **Answered**
Chosen Option : **1**

Q.16 Select the most appropriate ANTONYM of the given word.

Modest

Ans
✗ 1. Unhappy
✓ 2. Conceited
✗ 3. Sullen
✗ 4. Glum

Question ID : **65497842356**
Status : **Answered**
Chosen Option : **3**

Freshersnow

Q.17 Select the most appropriate meaning of the given idiom.

In the same breath

Ans
1. Try and hold your breath
2. Practice breathing exercises
3. Say two contradictory things at the same time
4. Able to get a foul smell

Question ID : **65497842358**
Status : **Answered**
Chosen Option : **3**

Q.18 Select the most appropriate synonym of the given word.

ostentatious

Ans
1. showy
2. tasteful
3. quick
4. sudden

Question ID : **65497843767**
Status : **Not Answered**
Chosen Option : **--**

Q.19 Select the option that expresses the given sentence in active voice.

All weapons were surrendered by them.

Ans
1. They had surrendered all weapons.
2. They surrendered all weapons.
3. They are surrendering all weapons.
4. They have surrendered all weapons.

Question ID : **65497843554**
Status : **Answered**
Chosen Option : **2**

Q.20 Select the most appropriate option to substitute the underlined segment in the given sentence. If there is no need to substitute it, select 'No substitution required.'

A tigress <u>has given birth</u> to a cub in the Ranthambore Tiger Reserve, taking the big cat population to 78.

Ans
1. was birthed
2. has give birth
3. is given births
4. no substitution required

Question ID : **65497843765**
Status : **Answered**
Chosen Option : **4**

Freshersnow

Comprehension:

In the following passage, some words have been deleted. Read the passage carefully and select the most appropriate option to fill in each blank.

The rise in the Irrawaddy dolphin (1) _____ in Chilika can be attributed to the eviction of (2) _____ fish enclosures. After thousands of hectares of Chilika lake were made (3) _____ free, Irrawaddy dolphins found unobstructed area for movement. (4) _____, due to the COVID-19 lockdown last year, there were comparatively fewer tourist boats on Chilika lake, which made it (5) _____ for dolphins to move from one part of the lake to another.

SubQuestion No : 21

Q.21 Select the most appropriate option to fill in blank no.1.

Ans

✗ 1. natives

✗ 2. inhabitants

✓ 3. population

✗ 4. clan

Question ID : **65497843152**
Status : **Answered**
Chosen Option : **1**

Comprehension:

In the following passage, some words have been deleted. Read the passage carefully and select the most appropriate option to fill in each blank.

The rise in the Irrawaddy dolphin (1) _____ in Chilika can be attributed to the eviction of (2) _____ fish enclosures. After thousands of hectares of Chilika lake were made (3) _____ free, Irrawaddy dolphins found unobstructed area for movement. (4) _____, due to the COVID-19 lockdown last year, there were comparatively fewer tourist boats on Chilika lake, which made it (5) _____ for dolphins to move from one part of the lake to another.

SubQuestion No : 22

Q.22 Select the most appropriate option to fill in blank no.2.

Ans

✗ 1. unconstitutional

✓ 2. illegal

✗ 3. unwarranted

✗ 4. illegitimate

Question ID : **65497843153**
Status : **Answered**
Chosen Option : **2**

FreshersNow

Comprehension:

In the following passage, some words have been deleted. Read the passage carefully and select the most appropriate option to fill in each blank.

The rise in the Irrawaddy dolphin (1) _____ in Chilika can be attributed to the eviction of (2) _____ fish enclosures. After thousands of hectares of Chilika lake were made (3) _____ free, Irrawaddy dolphins found unobstructed area for movement. (4) _____, due to the COVID-19 lockdown last year, there were comparatively fewer tourist boats on Chilika lake, which made it (5) _____ for dolphins to move from one part of the lake to another.

SubQuestion No : 23

Q.23 Select the most appropriate option to fill in blank no.3.

Ans

✗ 1. intervention

✗ 2. trespass

✗ 3. confiscation

✓ 4. encroachment

Question ID : **65497843154**
Status : **Answered**
Chosen Option : **4**

Comprehension:

In the following passage, some words have been deleted. Read the passage carefully and select the most appropriate option to fill in each blank.

The rise in the Irrawaddy dolphin (1) _____ in Chilika can be attributed to the eviction of (2) _____ fish enclosures. After thousands of hectares of Chilika lake were made (3) _____ free, Irrawaddy dolphins found unobstructed area for movement. (4) _____, due to the COVID-19 lockdown last year, there were comparatively fewer tourist boats on Chilika lake, which made it (5) _____ for dolphins to move from one part of the lake to another.

SubQuestion No : 24

Q.24 Select the most appropriate option to fill in blank no.4.

Ans

✗ 1. Nevertheless

✗ 2. Whereas

✗ 3. However

✓ 4. Moreover

Question ID : **65497843155**
Status : **Answered**
Chosen Option : **3**

FreshersNow

Comprehension:

In the following passage, some words have been deleted. Read the passage carefully and select the most appropriate option to fill in each blank.

The rise in the Irrawaddy dolphin (1) _____ in Chilika can be attributed to the eviction of (2) _____ fish enclosures. After thousands of hectares of Chilika lake were made (3) _____ free, Irrawaddy dolphins found unobstructed area for movement. (4) _____, due to the COVID-19 lockdown last year, there were comparatively fewer tourist boats on Chilika lake, which made it (5) _____ for dolphins to move from one part of the lake to another.

SubQuestion No : 25

Q.25 Select the most appropriate option to fill in blank no.5.

Ans

✗ 1. hurtful

✗ 2. disturbing

✗ 3. detrimental

✓ 4. conducive

Question ID : **65497843156**
Status : **Answered**
Chosen Option : **4**

Freshersnow